2年数学　チャレンジプリント

実施日　　月　　日

15 平行線と角(2)

組　氏名

1　平行線と角

①

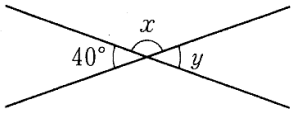

∠x

∠y

②

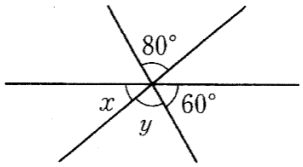

∠x

∠y

③

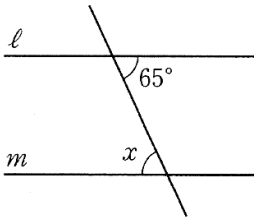

④

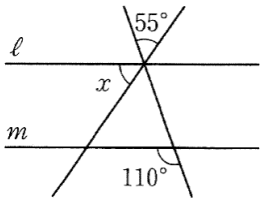

⑤

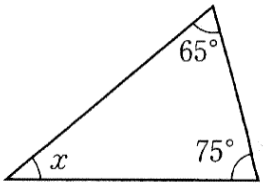

⑥

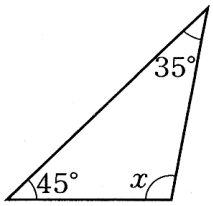

⑦

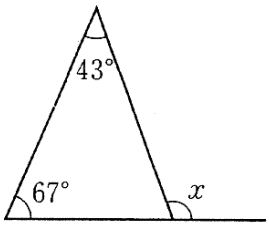

⑧

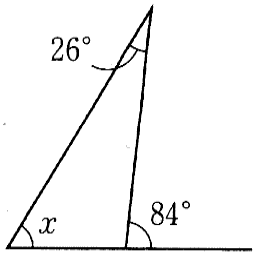

⑨

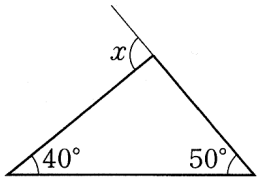

⑩

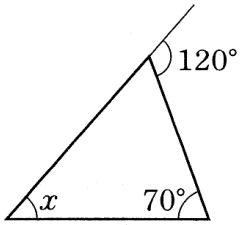

帯広市教育研究所